Count and Graph

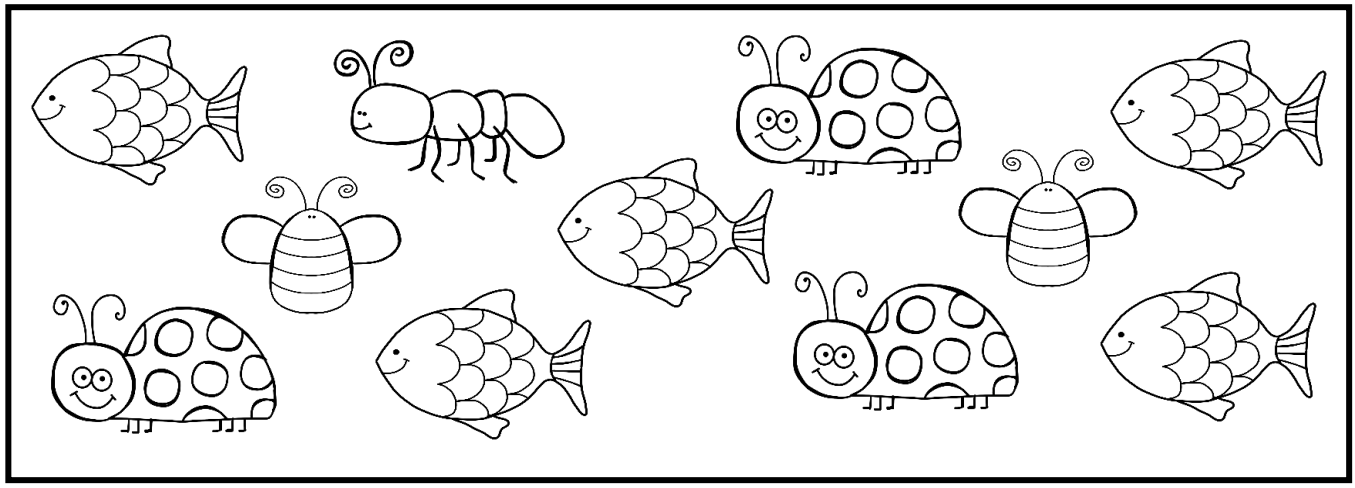

5.				
4.				
3.				
2.				
1.				
	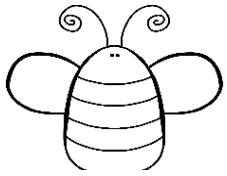	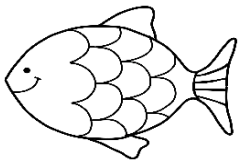	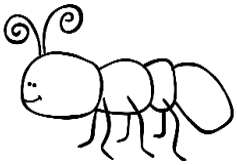	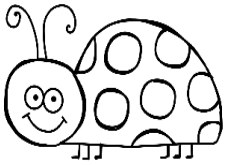

Answer the question about the graph.

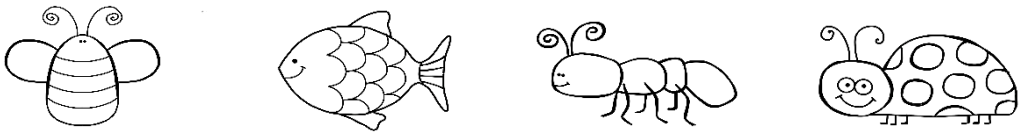

has the most.

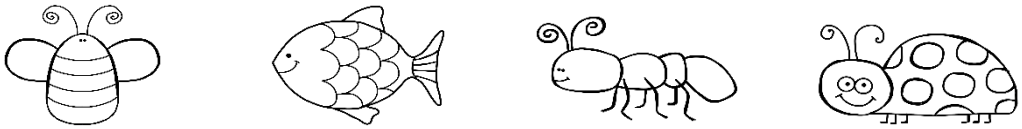

has the least.

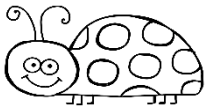

has more than

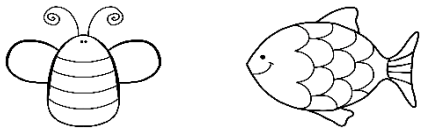

.

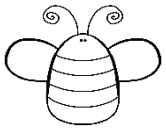

has less than

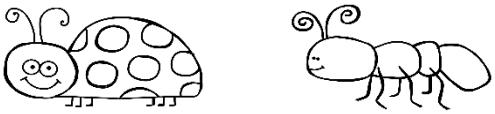

.

How many

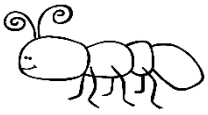

do you need to equal

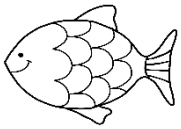

?

1	2	3	4